Work sheet

COUNTING ON MONEY

Coin Counting

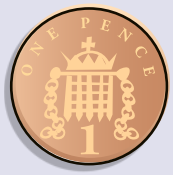

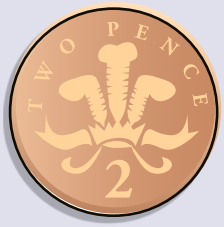

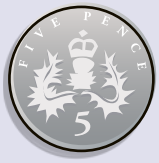

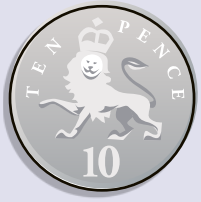

How much is each coin worth?

Draw a line from each coin to the correct amount.

10 pence

50 pence

1 pence

1 pound

20 pence

2 pound

5 pence

2 pence

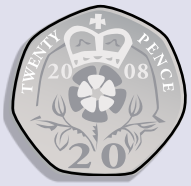
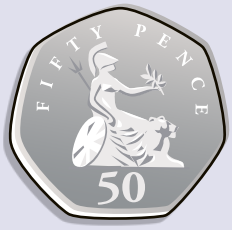
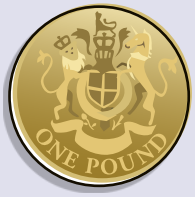
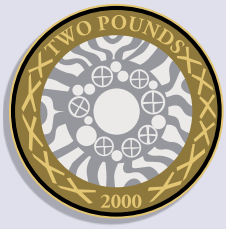

Now draw in the blank coins below.

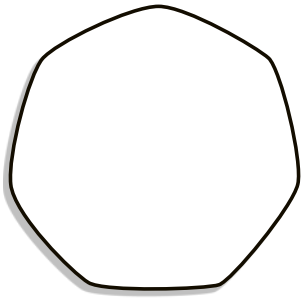

50p

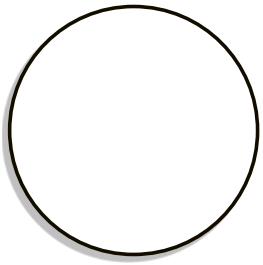

10p

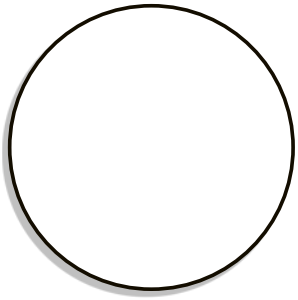

2p

Provided by Nationwide - available on www.NationwideEducation.co.uk